UNIVERSITY OF CAMBRIDGE INTERNATIONAL EXAMINATIONS
General Certificate of Education Advanced Subsidiary Level and Advanced Level

GEOGRAPHY **9696/01**

Paper 1 Core Geography **October/November 2007**

INSERT

3 hours

READ THESE INSTRUCTIONS FIRST

This Insert contains all the Figures referred to in the questions.

This document consists of **5** printed pages and **3** blank pages.

© UCLES 2007
UNIVERSITY of CAMBRIDGE International Examinations

https://xtremepape.rs/

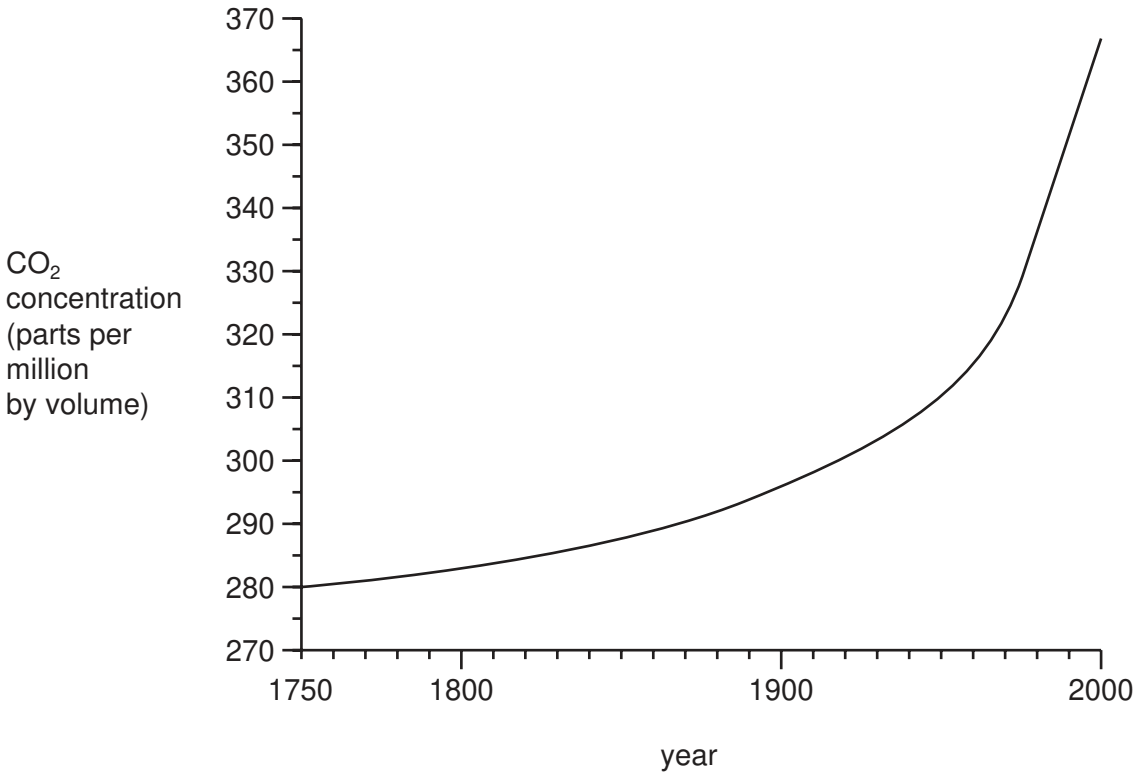

Fig. 1 for Question 2

Concentration of carbon dioxide in the atmosphere at Mauna Loa, Hawaii, 1750–2000

https://xtremepape.rs/

Fig. 3 for Question 4

A model of south-east Asian cities

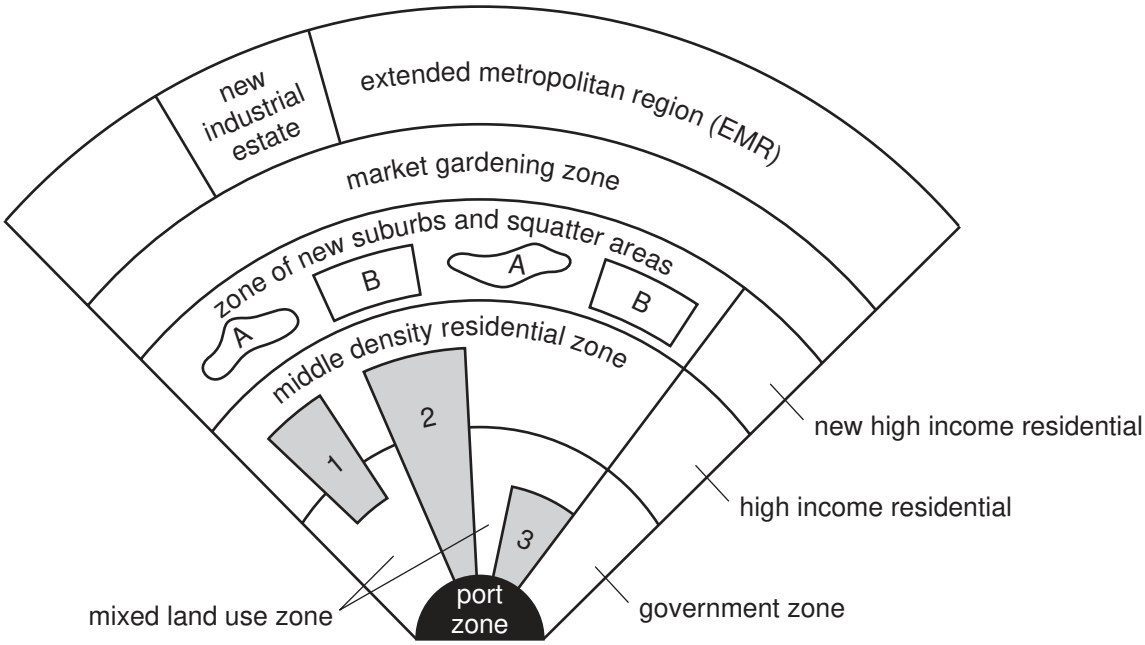

KEY

	commercial zones
1	Indian
2	Chinese
3	Western
A	squatter settlements
B	new suburbs

https://xtremepape.rs/

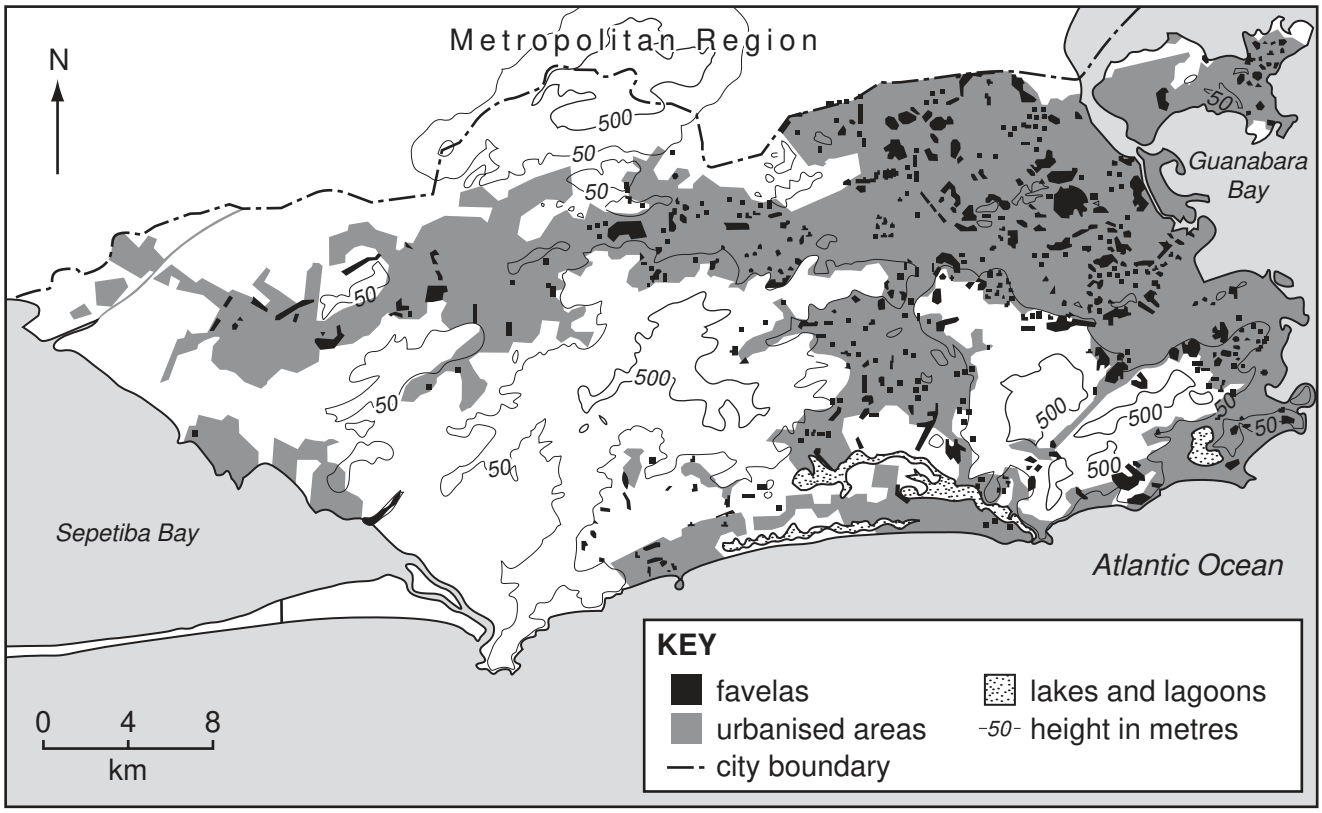

Fig. 4 for Question 10

Distribution of *favelas* (squatter settlements) in Rio de Janeiro, Brazil, 1997

https://xtremepape.rs/

BLANK PAGE

https://xtremepape.rs/

BLANK PAGE

https://xtremepape.rs/

BLANK PAGE

University of Cambridge International Examinations is part of the Cambridge Assessment Group. Cambridge Assessment is the brand name of University of Cambridge Local Examinations Syndicate (UCLES), which is itself a department of the University of Cambridge.

https://xtremepape.rs/